Kita für Zuhause

Vorschule

Mathematische Bildung

Formen zeichnen

Aufgabe:

- Vervollständige die Formen

VIERECK 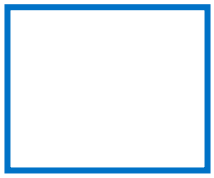	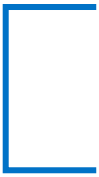	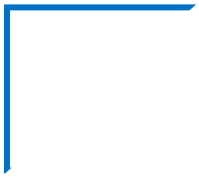	
DREIECK 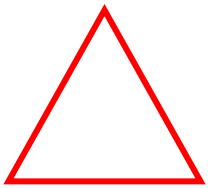	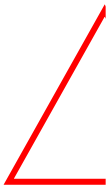	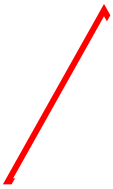	
KREIS 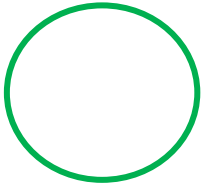	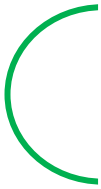	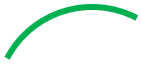	
KREUZ 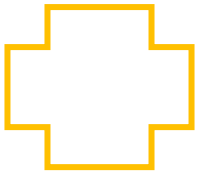	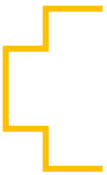	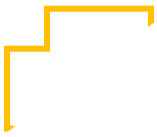	
PFEIL 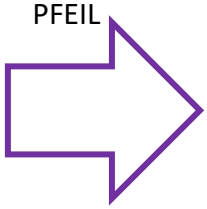	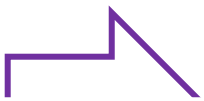	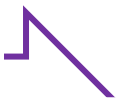	
STERN			

QUIRL Kinderhäuser e.V.